2nd February 2021
Pre learning quiz – Shape.

Match each shape to its name.
One has been done for you.

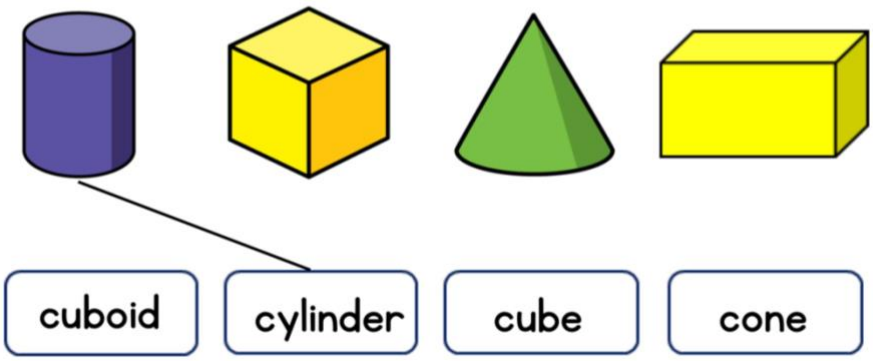

Circle the pyramids.

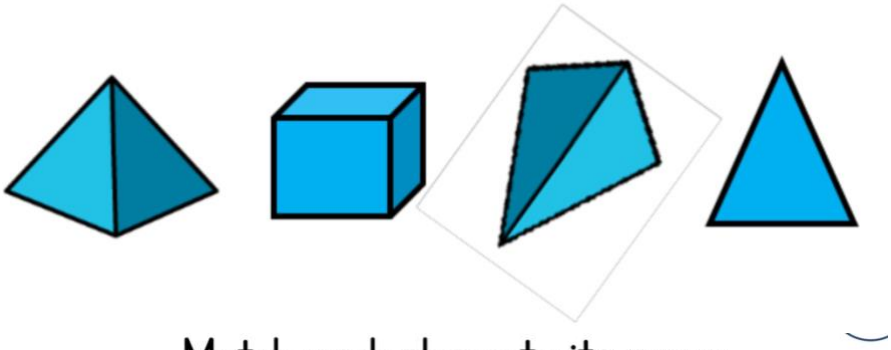

Match each shape to its name.
One has been done for you.

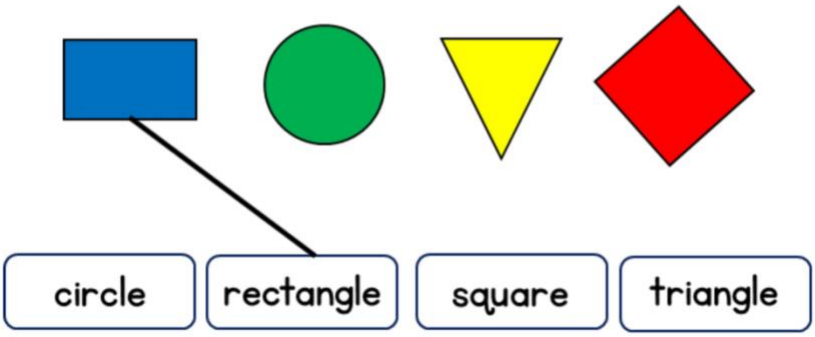

Sam has made a pattern.

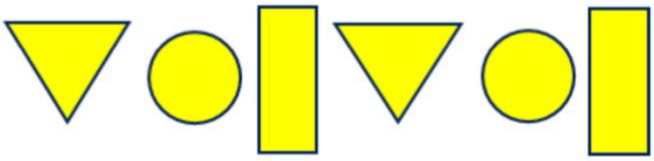

Draw the next two shapes in the pattern.

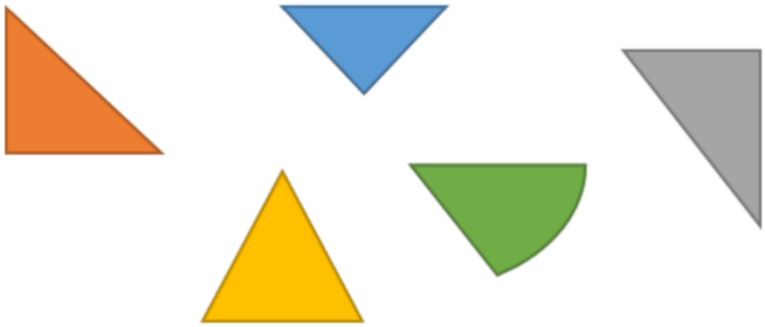

Circle the shape which is not a triangle.

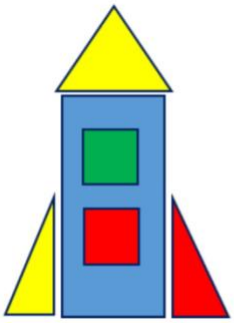

Ed makes a picture using shapes.
Complete the sentences to describe
Ed's picture.

There are ☐ squares.

There are ☐ triangles.

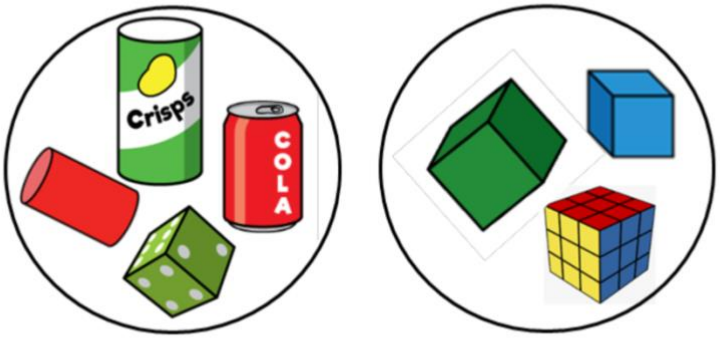

Seb has sorted some 3D shapes.

Put a cross on the shape in the wrong group.