Look at the groups of 2s. Write the 2 times tables multiplication fact for them.

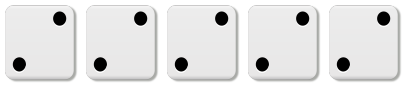	5 x 2 = 10
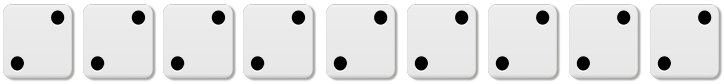	
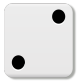	
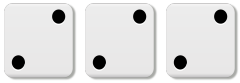	
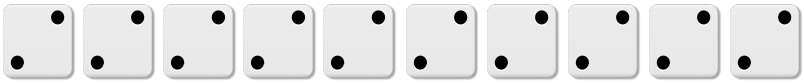	
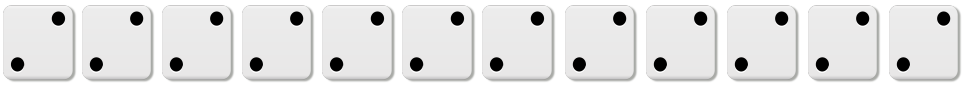	
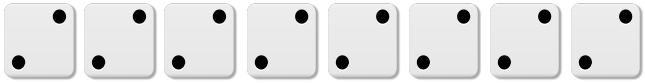	
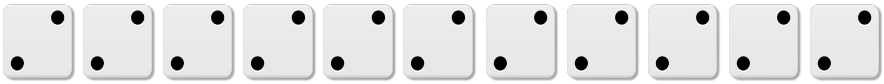	
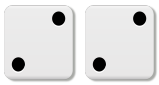	
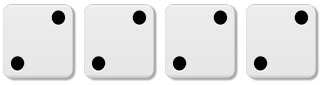	
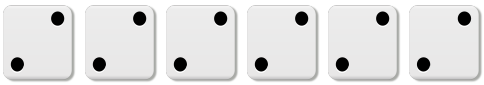	
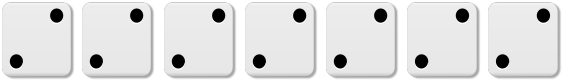	

masterthecurriculum.co.uk