LO: To identify right angles

Task one: Make a right-angle detector (like in the video). Circle the angles below that are right angles.

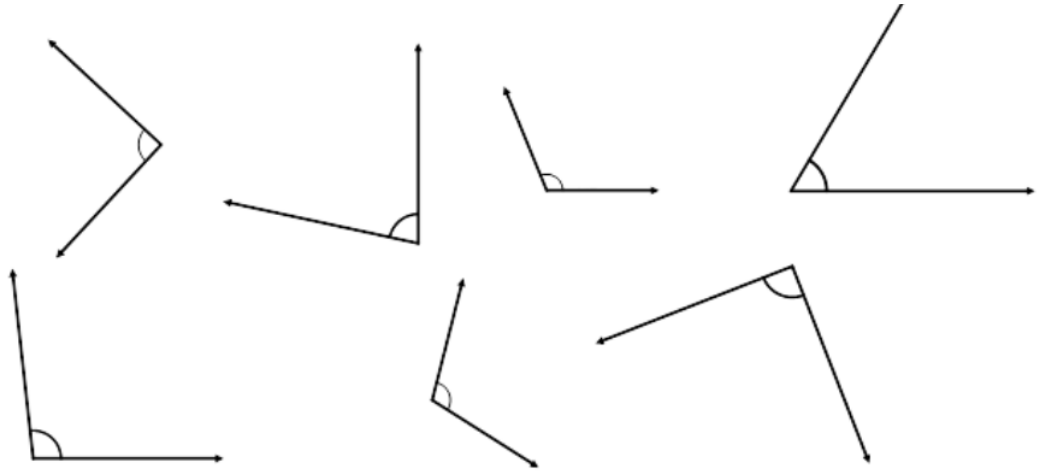

Task two: Circle the right angles in each shape.

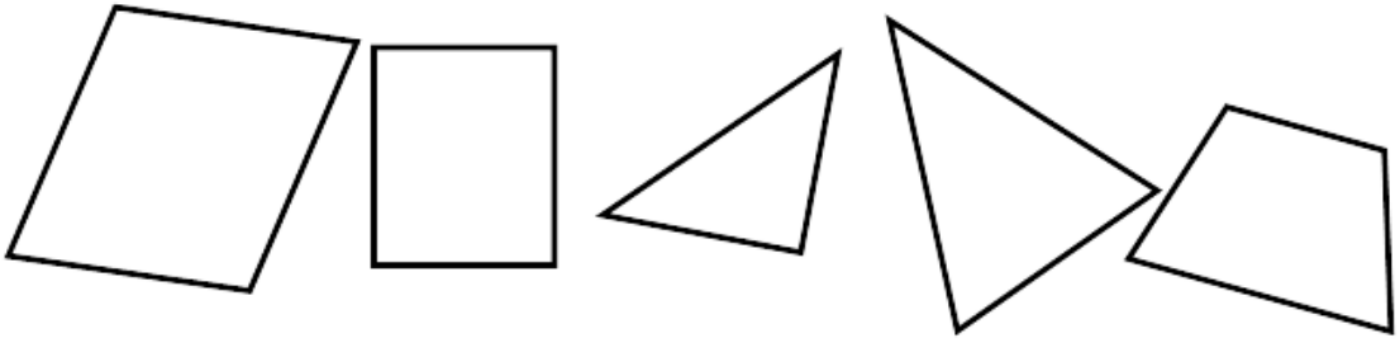

Task Three: Using the clocks, draw hand to show right angles.

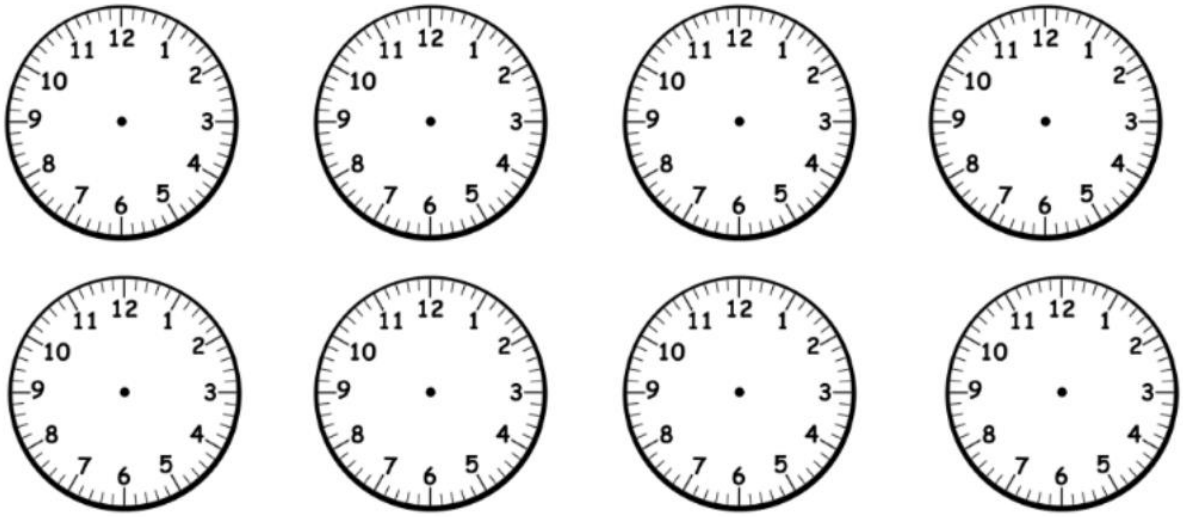

Challenge: Can you write down what time each clock shows?