Number Bonds to 10

Can you find the two numbers which total 10? Circle them.

1 9 7	5 9 5	5 10 0	7 4 3
8 2 0	6 10 4	4 8 2	1 9 5
0 1 10	5 5 0	6 10 4	7 3 9

Number Bonds to 10

Can you find the two numbers which total 10? Circle them.

1 9 7	5 9 5	5 10 0	7 4 3
8 2 0	6 10 4	4 8 2	1 9 5
0 1 10	5 5 0	6 10 4	7 3 9

Number Bonds to 10

Can you find the two numbers which total 10? Circle them.

7 1 9 4	5 7 5 8	10 0 8 5	5 6 7 3
2 8 6 6	9 5 1 10	4 2 3 6	3 8 7 4
0 6 2 10	0 8 2 4	1 9 0 4	10 4 0 2

Number Bonds to 10

Can you find the two numbers which total 10? Circle them.

7	1
9	4

5	7
5	8

10	0
8	5

5	6
7	3

2	8
6	6

9	5
1	10

4	2
3	6

3	8
7	4

0	6
2	10

0	8
2	4

1	9
0	4

10	4
0	2

Number Bonds to 10

The numbers in each box add up to 10. Can you find the missing number?

5, 1, 4	5, ☐, 2	☐, 1, 9	☐, 3, 3
☐, 2, 2	1, ☐, 0	☐, 3, 5	☐, 1, 7
☐, 1, 1	2, ☐, 2	☐, 0, 5	☐, 5, 4

Number Bonds to 10

The numbers in each box add up to 10. Can you find the missing number?

5	1	4
5	3	2
0	1	9
4	3	3
6	2	2
1	9	0
2	3	5
2	1	7
8	1	1
2	6	2
5	0	5
1	5	4