23.2.21 - Year 1 Maths

Tuesday – L.O. To order numbers within 50

Watch lesson's from week 6 on the White Rose home learning to recap your knowledge of numbers to 50.

Order numbers within 50 ★☆☆

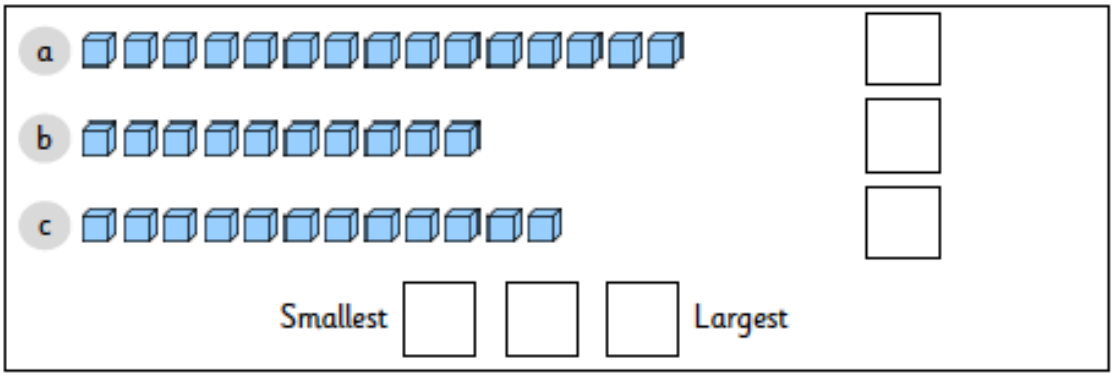

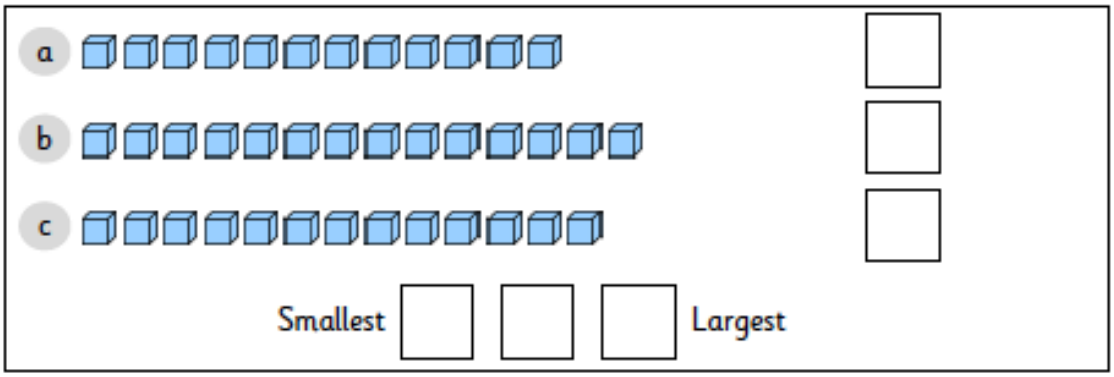

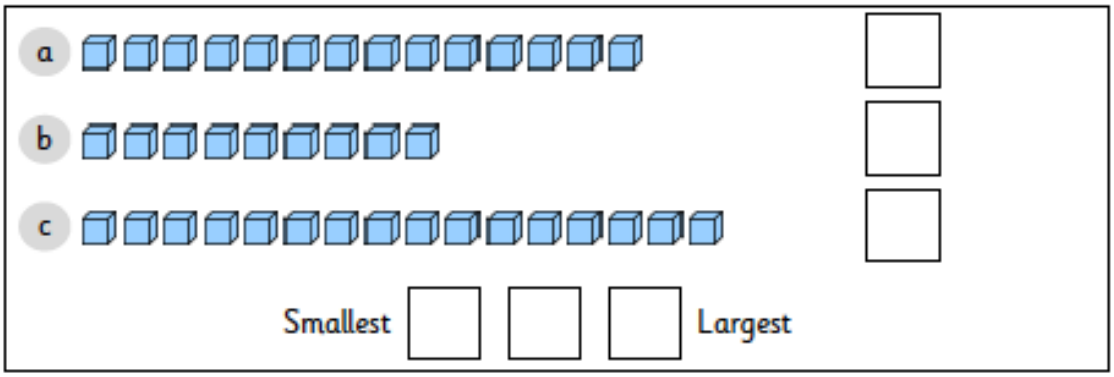

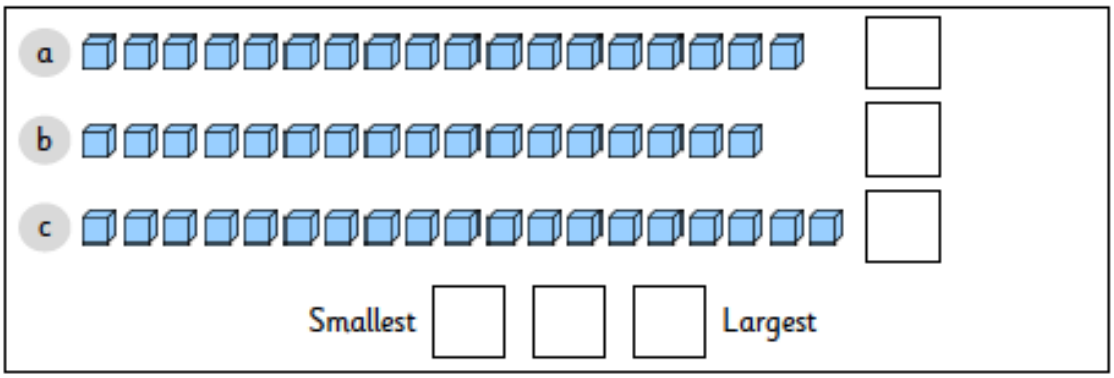

1 Write the total of each group. Then order the groups from smallest to largest.

Order numbers within 50

1 Write the total of each group. Then order the groups from smallest to largest.

a

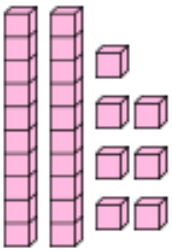

b

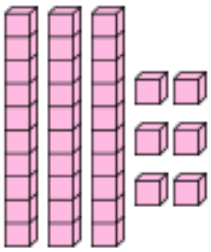

c

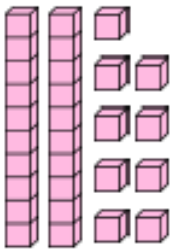

Smallest ☐ ☐ ☐ Largest

a

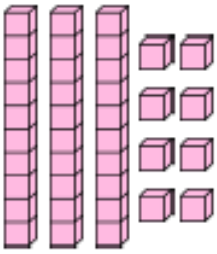

b

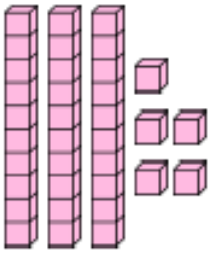

c

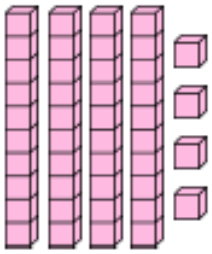

Smallest ☐ ☐ ☐ Largest

2 Order the shaded numbers from least to most.

a

1	2	3	4	5	6	7	8	9	10
11	12	13	14	15	16	17	18	19	20
21	22	23	24	25	26	27	28	29	30

☐ ☐ ☐
Least Most

b

11	12	13	14	15	16	17	18	19	20
21	22	23	24	25	26	27	28	29	30
31	32	33	34	35	36	37	38	39	40

☐ ☐ ☐
Least Most

c

21	22	23	24	25	26	27	28	29	30
31	32	33	34	35	36	37	38	39	40
41	42	43	44	45	46	47	48	49	50

☐ ☐ ☐
Least Most

Order numbers within 50

1 Write the total of each group. Then order the groups from smallest to largest.

a

b

c

Smallest ☐ ☐ ☐ Largest

a

b

c

Smallest ☐ ☐ ☐ Largest

2 Order the groups using the comparison signs.

a b c

☐ < ☐ < ☐

a b c

☐ < ☐ < ☐

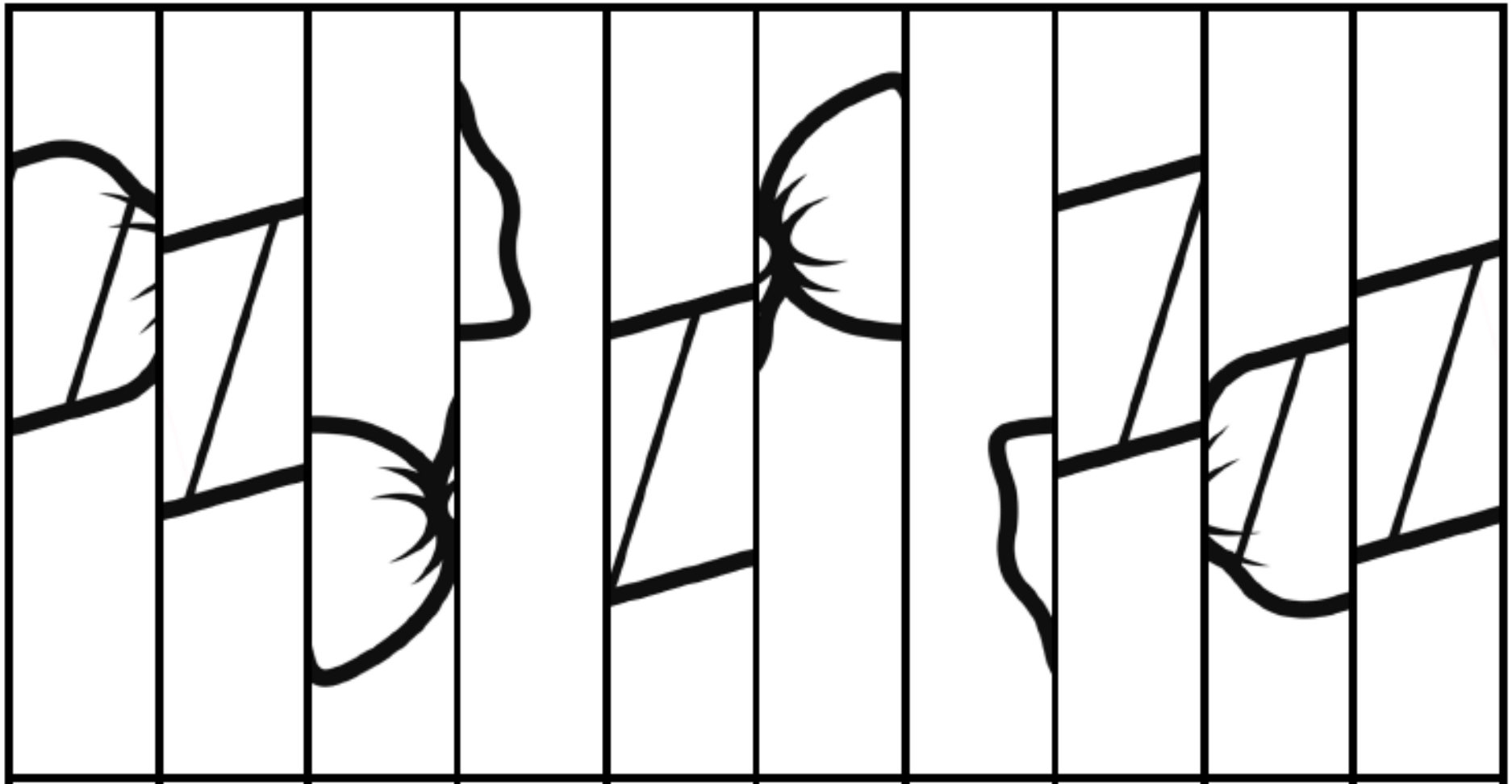

Cut the picture strips ordering them **smallest** to **greatest** to reveal a picture.

46	40	31	50	37	49	27	43	35	38

Cut out the numbers and order them from **smallest** to **greatest**. You may use equipment to help you.

11			
		27	
	33		
			47

22	37	19
44	14	31
36	40	45
17	29	25

Wednesday – L.O. To count in 2s

Watch lesson 1 and 2 on the White Rose links and complete the activities below. The questions are star rated in difficulty level. Please note you are only asked to complete **one** set of star rated questions per day.

★ ☆ ☆

1 Count in 2s to find the total.

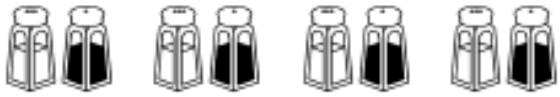

a How many salt and pepper pots are there?

There are _____ salt and pepper pots in total.

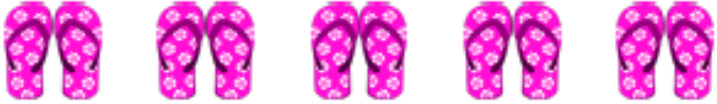

b How many flip-flops are there?

There are _____ flip-flops in total.

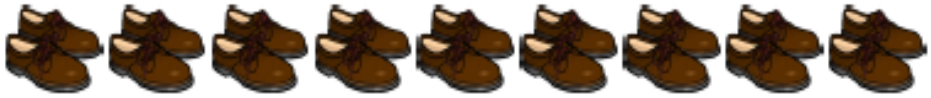

c How many shoes are there?

There are _____ shoes in total.

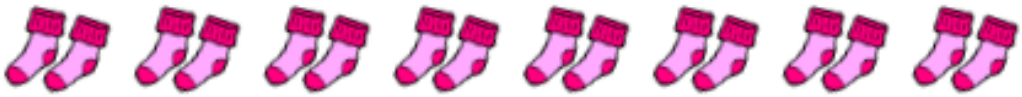

d How many socks are there?

There are _____ socks in total.

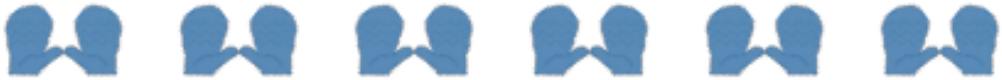

e How many mittens are there?

There are _____ mittens in total.

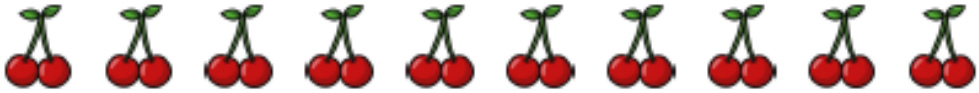

f How many cherries are there?

There are _____ cherries in total.

★ ☆ ☆

1 Count in 2s to complete the number lines.

a

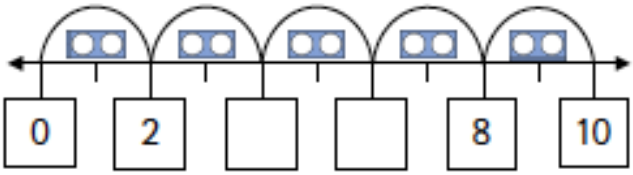

b

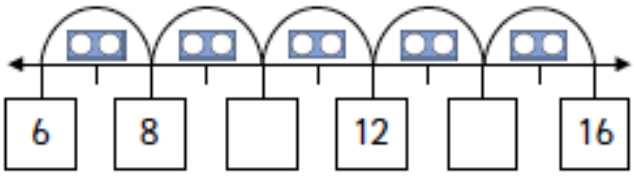

c

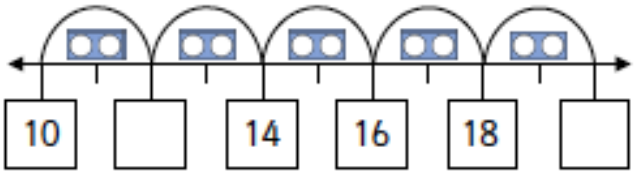

d

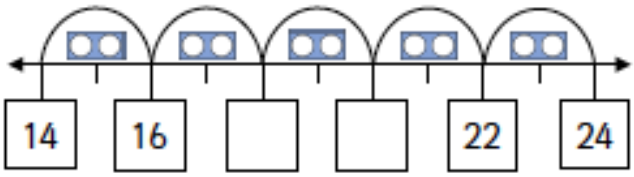

e

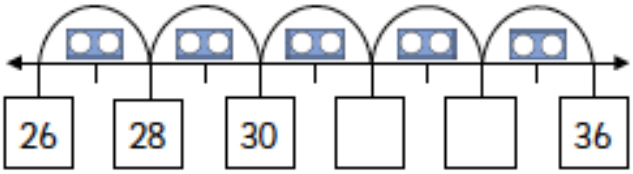

f

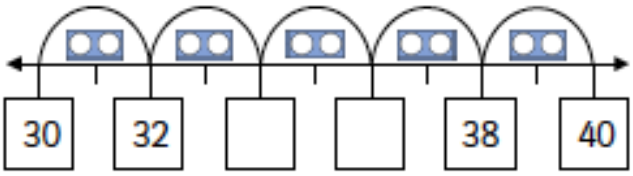

g

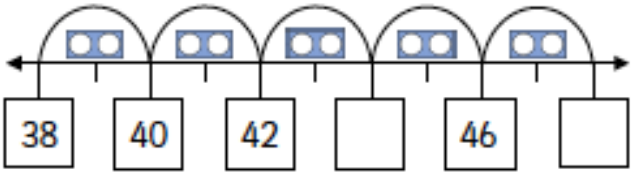

h

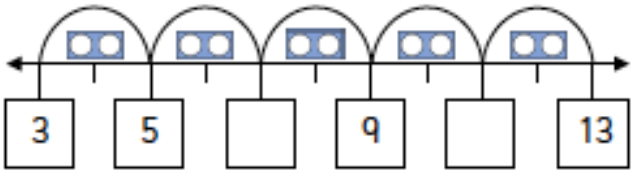

★★☆

1 Count in 2s to find the total.

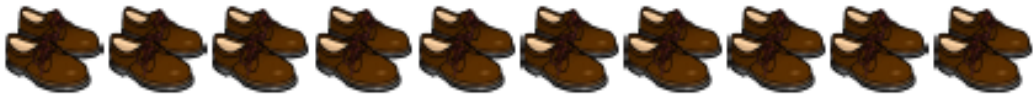

a How many shoes are there?

There are _____ shoes in total.

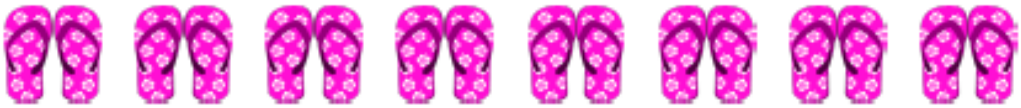

b How many flip-flops are there?

There are _____ flip-flops in total.

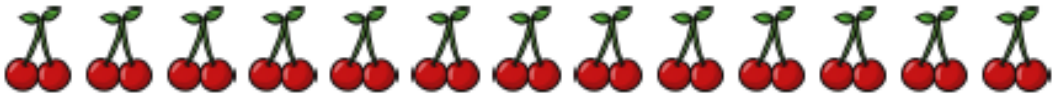

c How many cherries are there?

There are _____ cherries in total.

2 Complete the number tracks.

a	6			12			18			24
b			5				13	15		19
c	18				26		30		34	
d		28	30				38	40		
e	25				33	35				43
f		34			40	42	44			

★★☆

1 Count in 2s to complete the number lines.

a

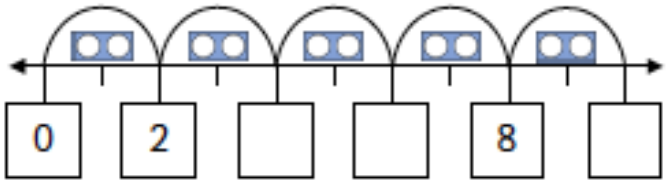

b

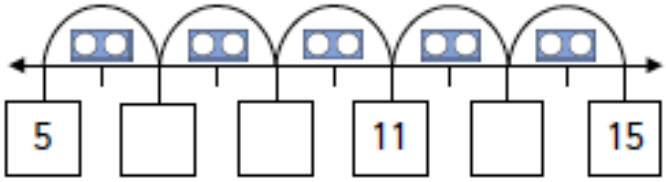

c

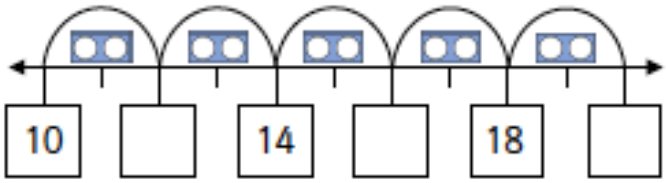

d

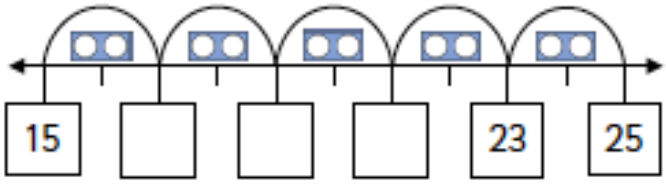

e

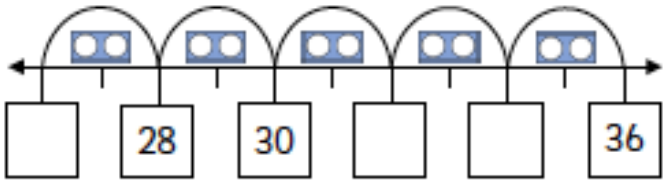

f

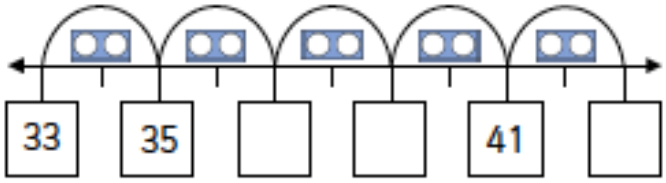

g

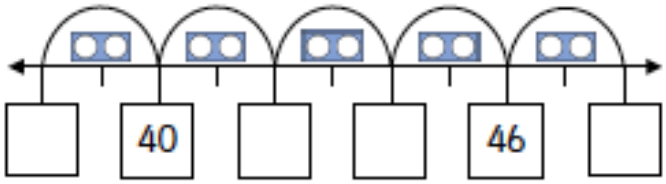

★★★

1 Complete the number tracks.

a	6					16				24
b	1	3								19
c		20						32		36
d	26									44
e					33					43
f								46		50

2 Complete the following word problems.

a There are 8 pencils. There are 2 pencils in each pot.
How many pots are there? _____.

b There are 20 apples. There are 2 apples in each bowl.
How many bowls are there? _____.

c There are 18 fish. There are 9 fish in each tank.
How many fish tanks are there? _____.

Thursday – L.O. To count in 5s

Watch lesson 3 and 4 on the White Rose links and complete the activities below. The questions are star rated in difficulty level. Please note you are only asked to complete **one** set of star rated questions per day.

★ ☆ ☆

1 Count in 5s to find the total. You may use equipment to help you.

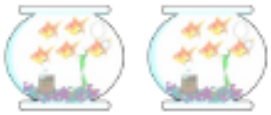

a How many fish are there?

There are _____ fish in total.

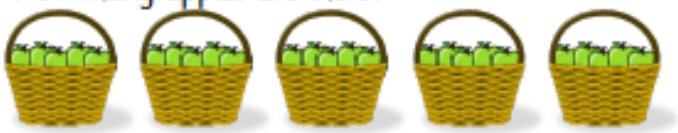

b How many apples are there?

There are _____ apples in total.

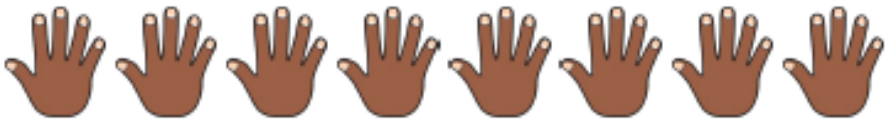

c How many fingers are there?

There are _____ fingers in total.

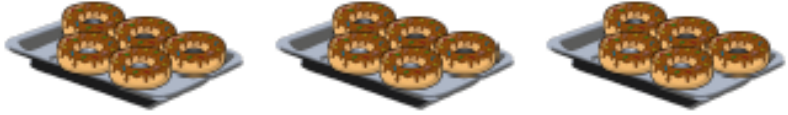

d How many doughnuts are there?

There are _____ doughnuts in total.

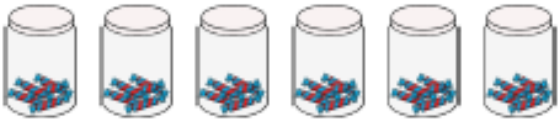

e How many sweets are there?

There are _____ sweets in total.

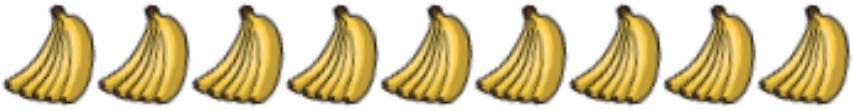

f How many bananas are there?

There are _____ bananas in total.

★ ☆ ☆

1 Count **forwards** in 5s to complete the number lines.

a

		10	15	20	

b

	10		20	25	

c

25		35	40		50

d

	25		35		45

e

15		25		35	

2 Count **backwards** in 5s to complete the number lines.

a

50	45			30	25

b

35		25		15	

c

25	20		10		0

★★☆

1 Count in 5s to find the total.

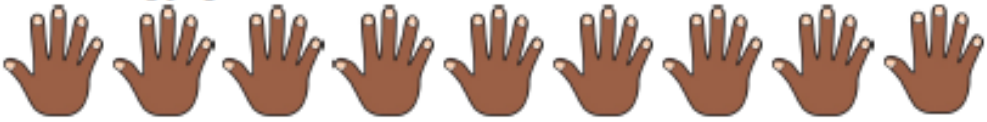

a How many fingers are there?

There are _____ fingers in total.

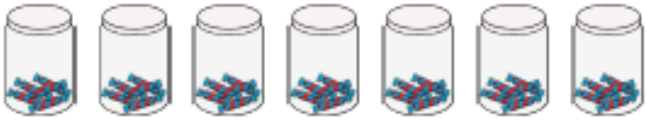

b How many sweets are there?

There are _____ sweets in total.

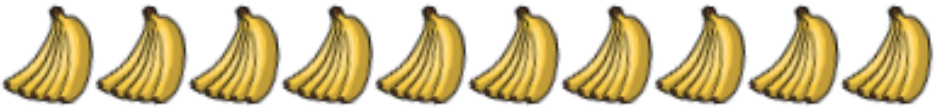

c How many bananas are there?

There are _____ bananas in total.

2 Complete the number tracks.

a

15		25		35	

b

			30	25	20

c

0	5				25

d

		35	40		

e

30			15		

f

50	45				

★★★

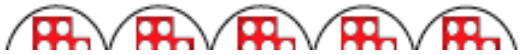

1 Count forwards in 5s to complete the number lines.

1 Complete the number tracks.

a	15	20				
b	45		35			
c	0					25
d	25				45	
e	30					5
f						25

2 Complete the following word problems.

2

a There are 25 lollies. There are 5 lollies in each bag.
How many bags are there? _____.

b There are 30 doughnuts. There are 5 doughnuts on each tray.
How many trays are there? _____.

c There are 45 marbles. There are 5 marbles in each box
How many boxes are there? _____.

d There are 35 oranges. There are 5 oranges in each bowl.
How many bowls are there? _____.

e There are 50 fish in total. There are 5 fish in each tank.
How many fish tanks are there? _____.

★★★

1 Count **forwards** in 5s to complete the number lines.

a

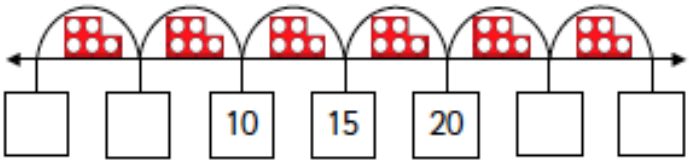

b

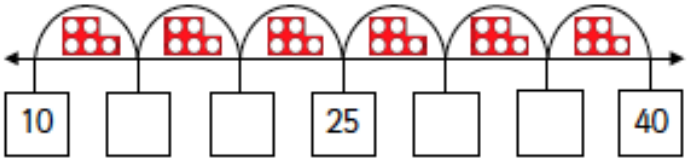

c

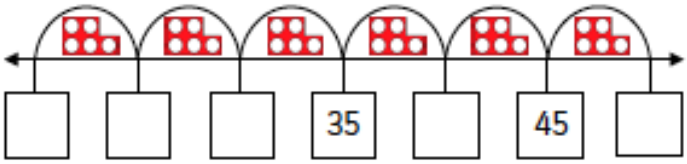

d

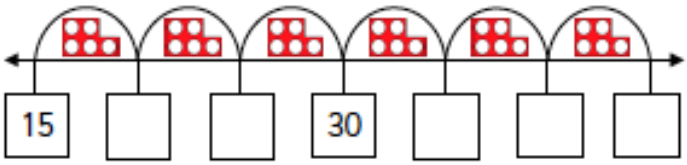

e

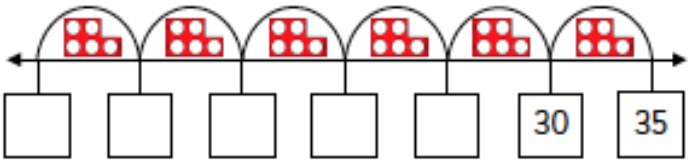

2 Count **backwards** in 5s to complete the number lines.

a

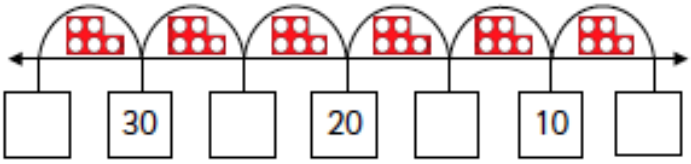

b

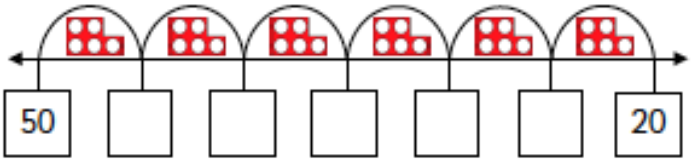

c

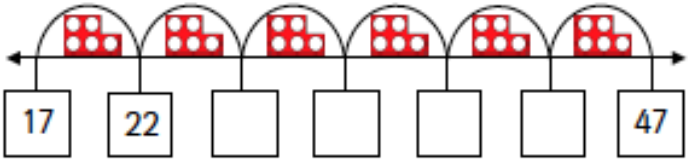