Look at the groups of 5s. Write the 5 times tables multiplication fact for them.

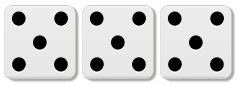	3 x 5 = 15
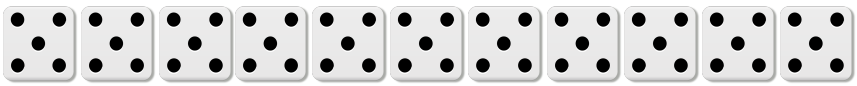	
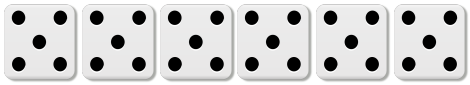	
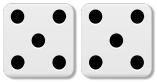	
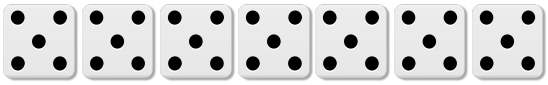	
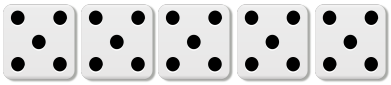	
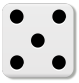	
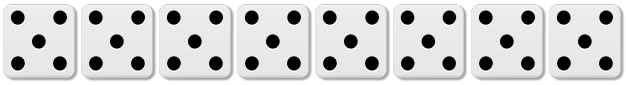	
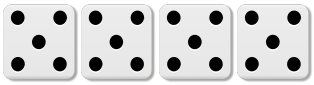	
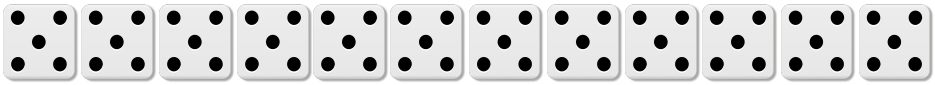	
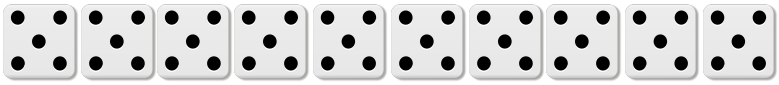	
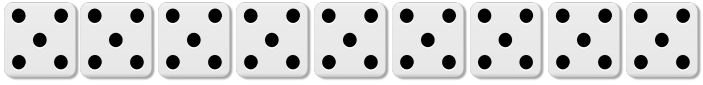	

masterthecurriculum.co.uk